For Live Classes, Recorded Lectures, Notes & Past Papers visit:
https://megalecture.com/

D.C Circuits

Question Paper

Level	O Level
Subject	Physics
Exam Board	Cambridge International Examinations
Unit	Electricity and Magnetism
Topic	D.C Circuits
Booklet	Question Paper

Time Allowed: **55 minutes**

Score: **/46**

Percentage: **/100**

Grade Boundaries:

Mega Lecture

youtube.com/MegaLecture
+92 336 7801123

For Live Classes, Recorded Lectures, Notes & Past Papers visit:
https://megalecture.com/

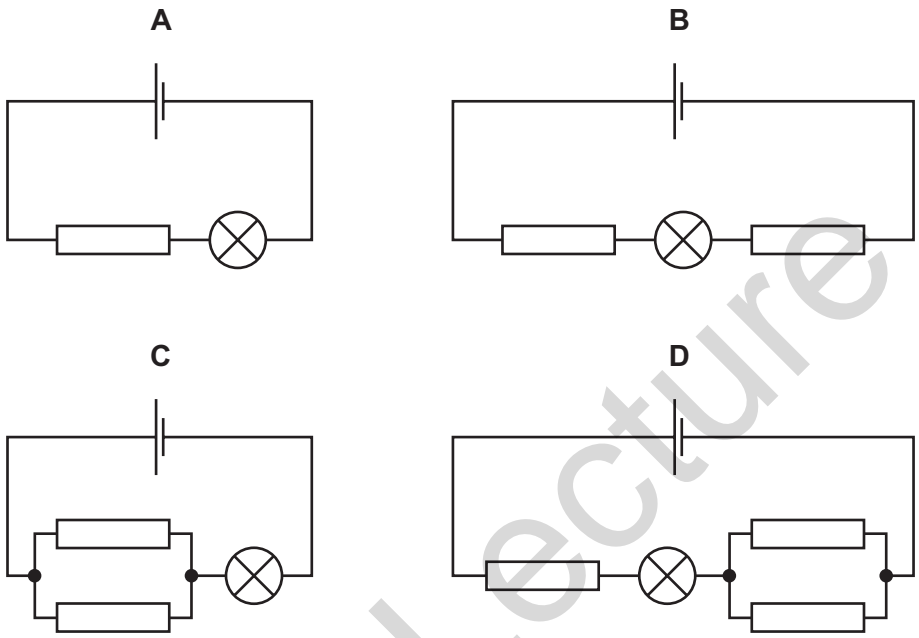

1 The cells, lamps and resistors in the circuits are identical.

In which circuit is the lamp the brightest?

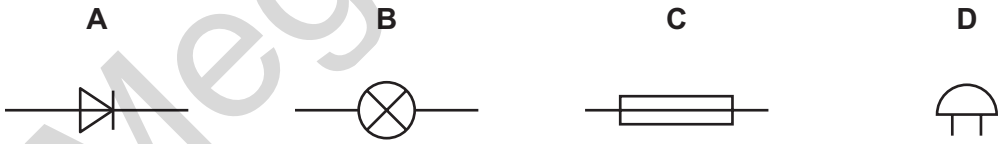

2 Which component, when used in a circuit, allows current to pass in only one direction?

Mega Lecture

youtube.com/MegaLecture
+92 336 7801123

For Live Classes, Recorded Lectures, Notes & Past Papers visit:
https://megalecture.com/

3

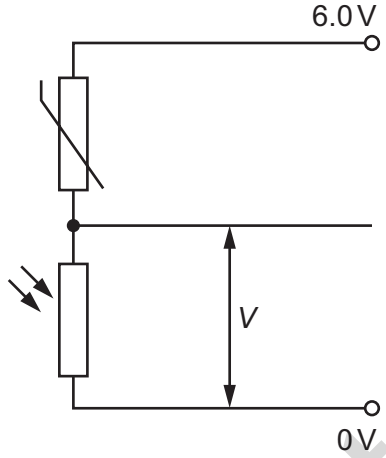

A potential divider consists of a thermistor and a light-dependent resistor (LDR).

Which conditions give the smallest voltage *V* across the LDR?

A cold and dark

B cold and light

C hot and dark

D hot and light

Mega Lecture

youtube.com/MegaLecture
+92 336 7801123

For Live Classes, Recorded Lectures, Notes & Past Papers visit:
https://megalecture.com/

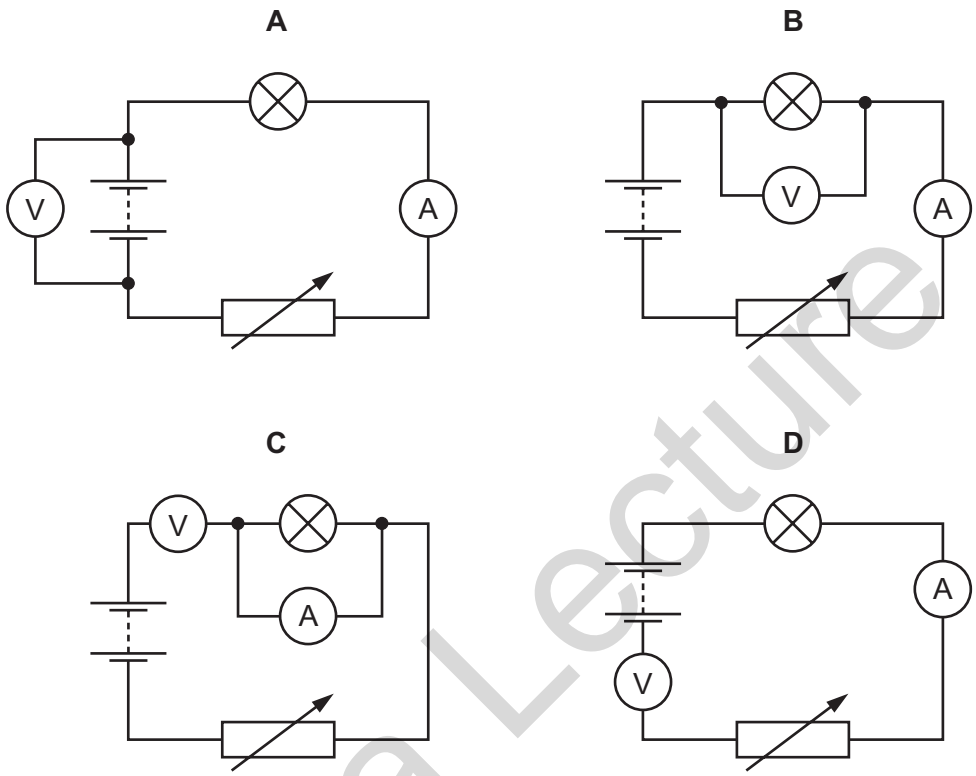

4 Which diagram shows the arrangement of the ammeter and voltmeter to obtain readings to find the power of a lamp?

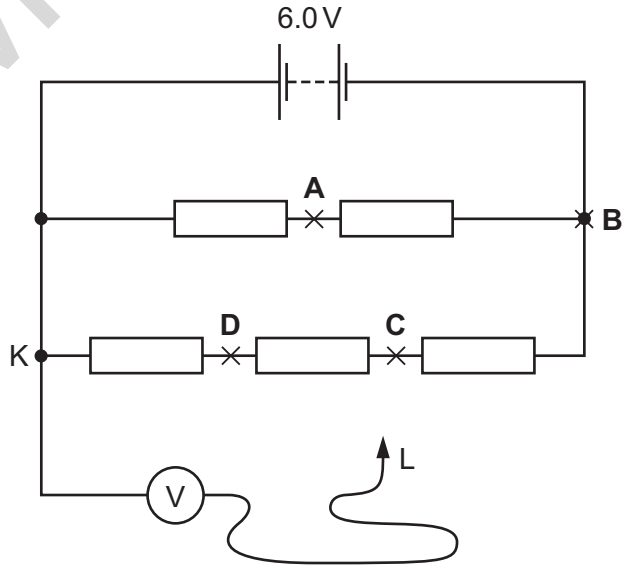

5 A 6.0 V battery is connected to a network containing five identical resistors. A voltmeter has one lead connected to point K as shown.

At which point should lead L be connected so that the voltmeter reads 3.0 V?

Mega Lecture

youtube.com/MegaLecture
+92 336 7801123

For Live Classes, Recorded Lectures, Notes & Past Papers visit:
https://megalecture.com/

6

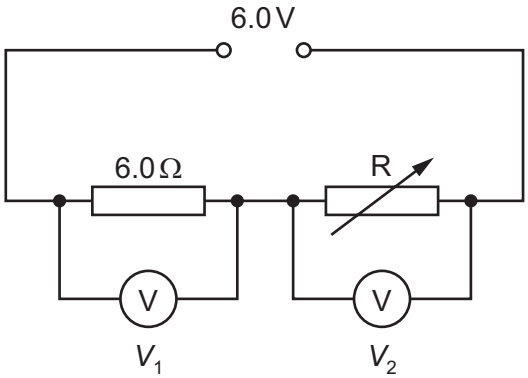

A potential divider is connected across the terminals of a 6.0 V supply.

When R is adjusted to 6.0 Ω, the voltmeter readings V_1 and V_2 are equal.

What happens to the readings when the resistance of R is then increased?

	V_1	V_2
A	decreases	decreases
B	decreases	increases
C	increases	decreases
D	increases	increases

Mega Lecture

youtube.com/MegaLecture
+92 336 7801123

For Live Classes, Recorded Lectures, Notes & Past Papers visit:
https://megalecture.com/

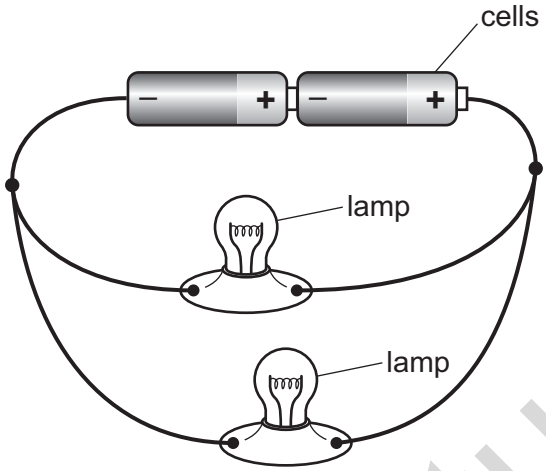

7 The diagram shows a circuit.

Which circuit diagram shows this circuit?

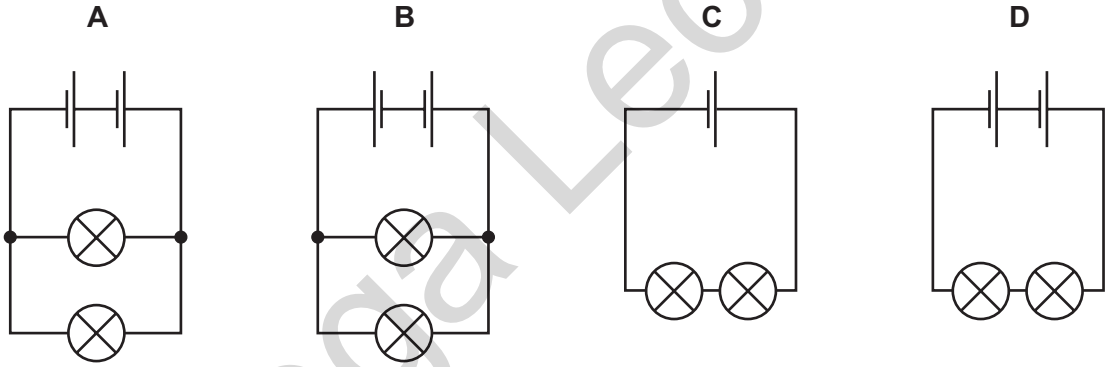

8 The diagram shows three resistors in parallel.

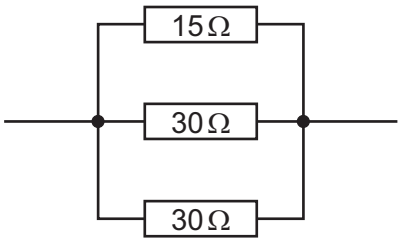

What is the combined resistance?

A 7.5 Ω **B** 15 Ω **C** 30 Ω **D** 75 Ω

Mega Lecture

youtube.com/MegaLecture
+92 336 7801123

For Live Classes, Recorded Lectures, Notes & Past Papers visit:
https://megalecture.com/

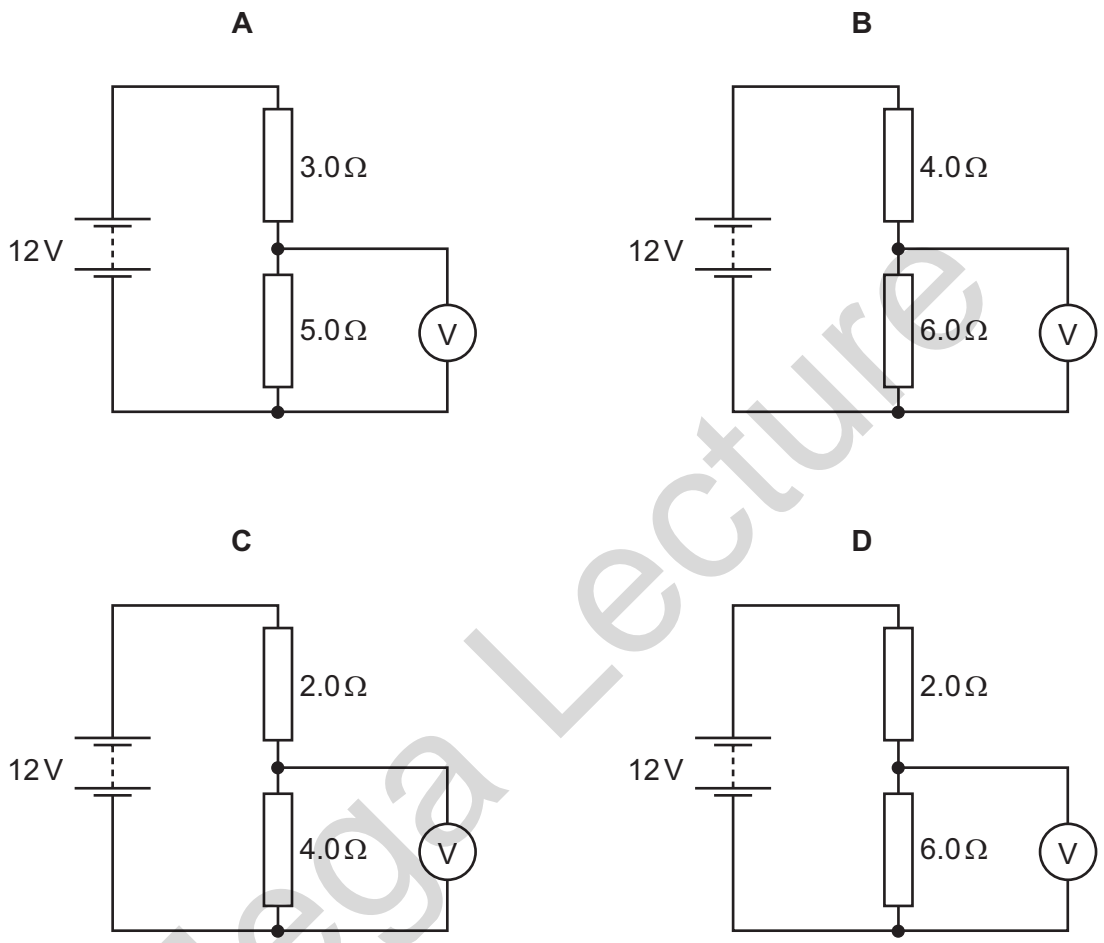

9 In which circuit is the voltmeter reading 7.2 V?

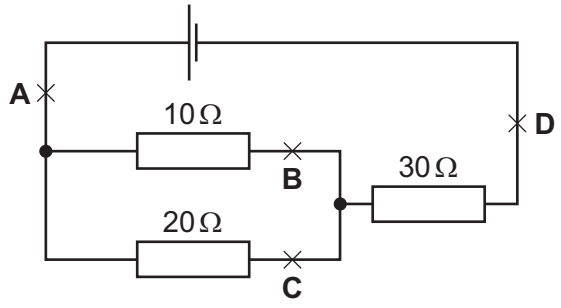

10 The diagram shows a circuit.

Where must an ammeter be connected to measure the smallest current?

Mega Lecture

youtube.com/MegaLecture
+92 336 7801123

For Live Classes, Recorded Lectures, Notes & Past Papers visit:
https://megalecture.com/

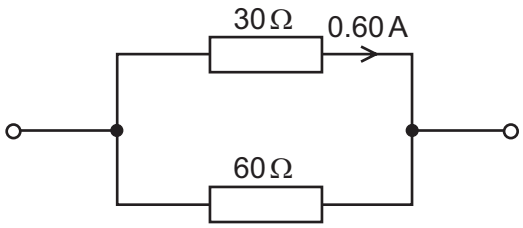

11 Two resistors of resistances 30 Ω and 60 Ω are arranged in parallel. The current in the 30 Ω resistor is 0.60 A.

What is the potential difference across the 60 Ω resistor?

A 9.0 V **B** 18 V **C** 36 V **D** 54 V

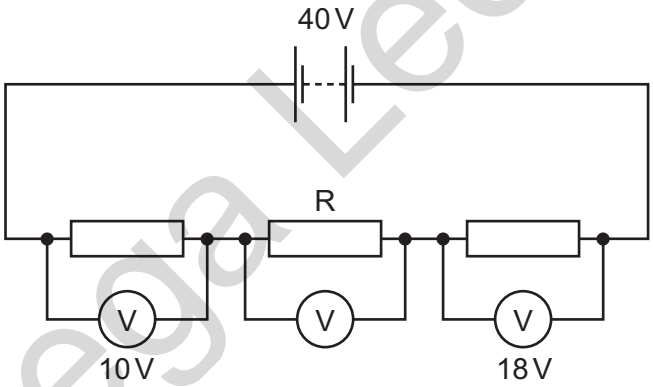

12 The circuit shows three resistors in series connected to a battery. Each resistor has a voltmeter across it and two of the voltages are shown.

What is the potential difference (p.d.) across the resistor R?

A 12 V **B** 22 V **C** 30 V **D** 68 V

Mega Lecture

youtube.com/MegaLecture
+92 336 7801123

For Live Classes, Recorded Lectures, Notes & Past Papers visit:
https://megalecture.com/

13 Which circuit contains a fuse and a diode?

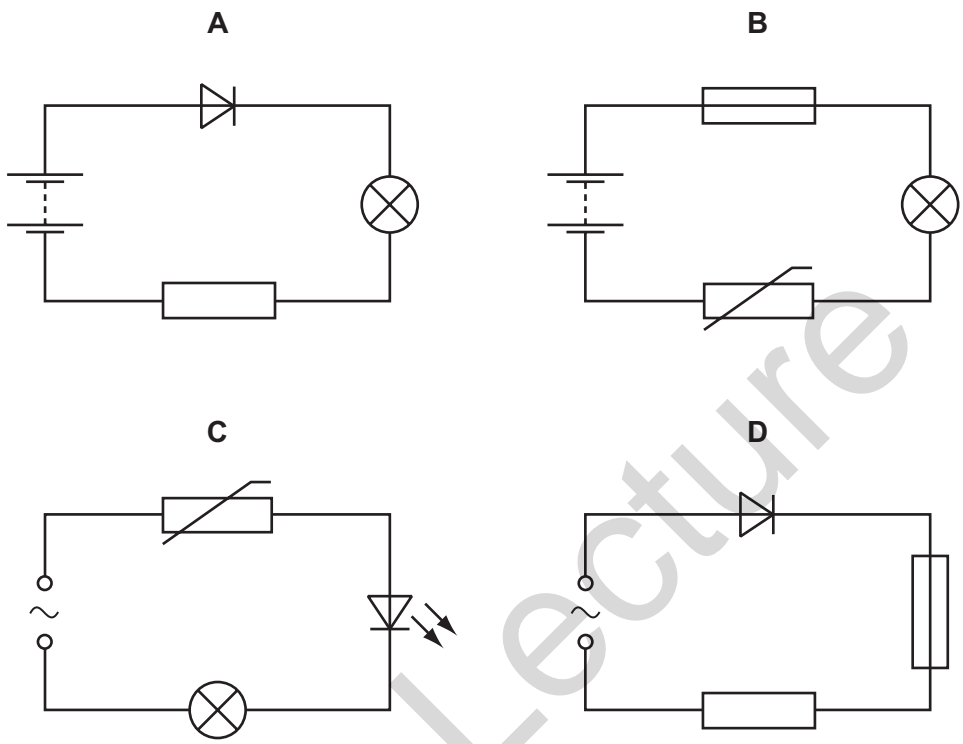

14 Four resistors of unequal resistances are connected to a power supply as shown.

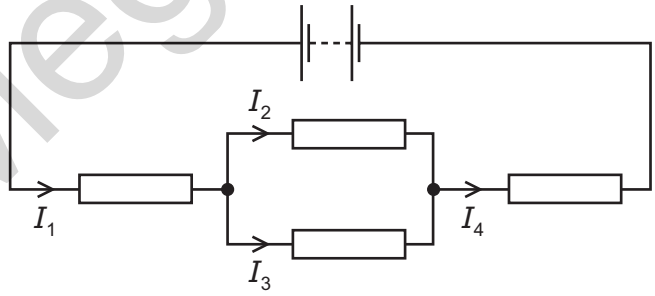

The currents in the four resistors are I_1, I_2, I_3 and I_4.

Which equation is correct?

A $I_1 = I_2 - I_3$

B $I_2 = I_1 + I_4$

C $I_3 = I_4 - I_1$

D $I_4 = I_2 + I_3$

Mega Lecture

youtube.com/MegaLecture
+92 336 7801123

For Live Classes, Recorded Lectures, Notes & Past Papers visit:
https://megalecture.com/

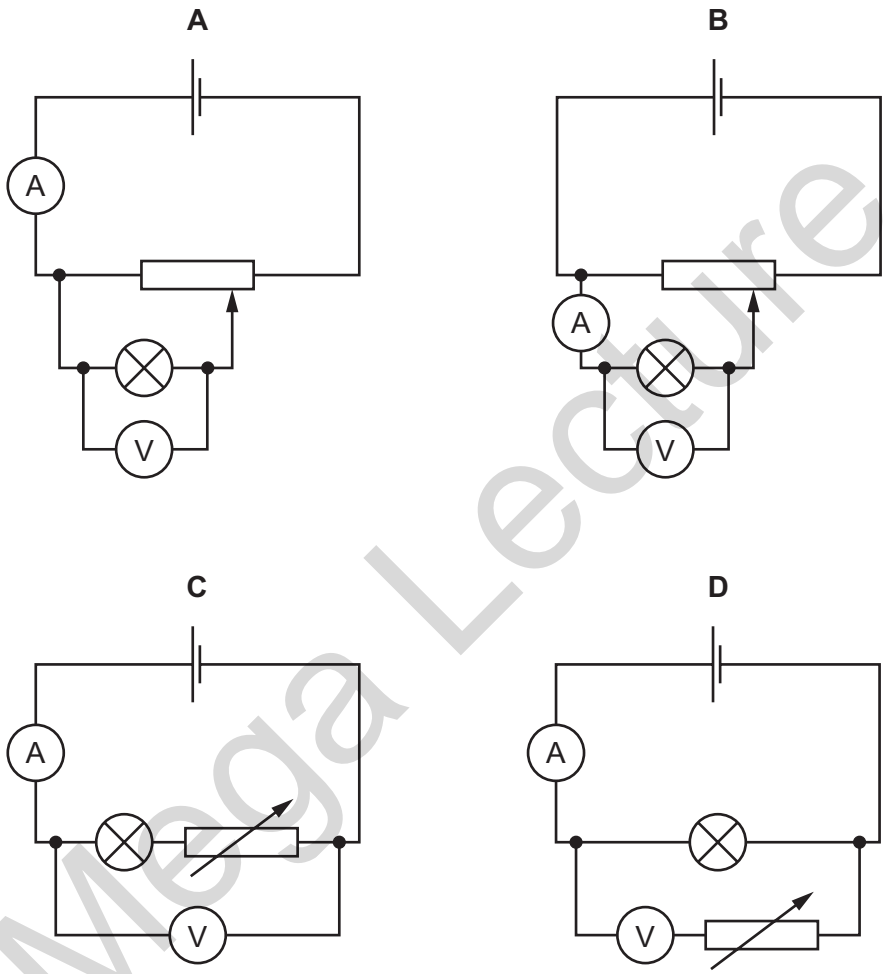

15 An experiment is set up to investigate how the current in a filament lamp changes with the potential difference across it.

Which circuit is correct?

Mega Lecture

youtube.com/MegaLecture
+92 336 7801123

For Live Classes, Recorded Lectures, Notes & Past Papers visit:
https://megalecture.com/

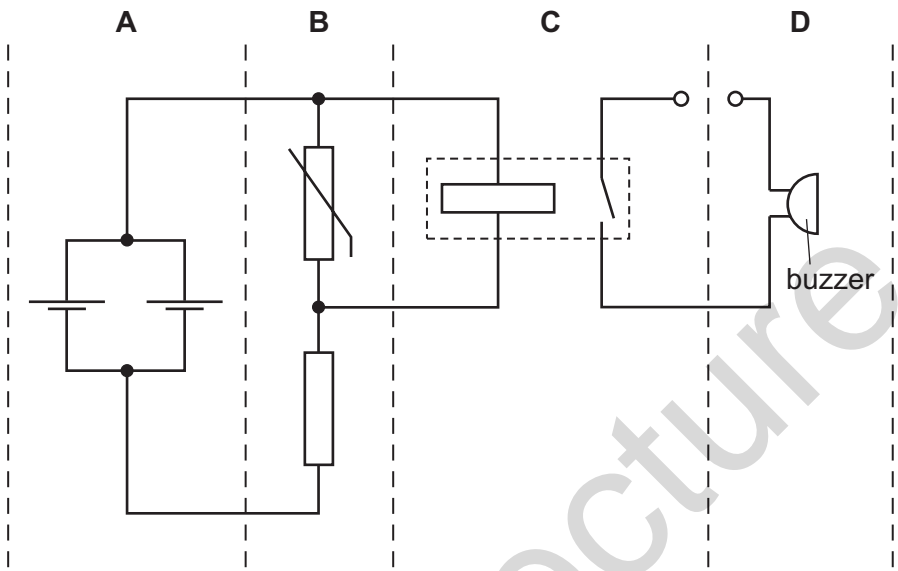

16 Which section of the circuit contains a potential divider?

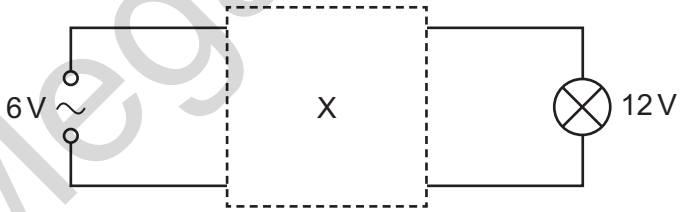

17 The diagram shows an electrical device X connected between a 6 V a.c. supply and a 12 V lamp

The lamp is seen to glow with normal brightness.

What is X?

A a capacitor

B a potential divider

C a relay

D a transformer

Mega Lecture

youtube.com/MegaLecture
+92 336 7801123

For Live Classes, Recorded Lectures, Notes & Past Papers visit:
https://megalecture.com/

18

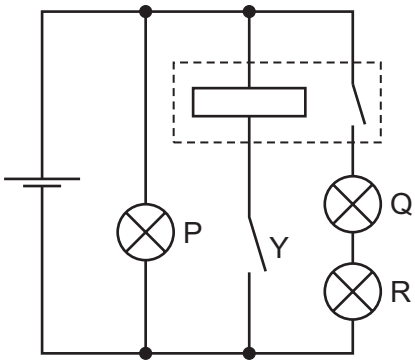

In the circuit shown, all lamps are identical. Lamp P lights with normal brightness.

Switch Y is closed and lamps come on.

Which row indicates the brightness of the lamps?

	P	Q	R
A	dim	dim	dim
B	normal	dim	dim
C	normal	off	off
D	off	normal	normal

Mega Lecture

youtube.com/MegaLecture
+92 336 7801123

For Live Classes, Recorded Lectures, Notes & Past Papers visit:
https://megalecture.com/

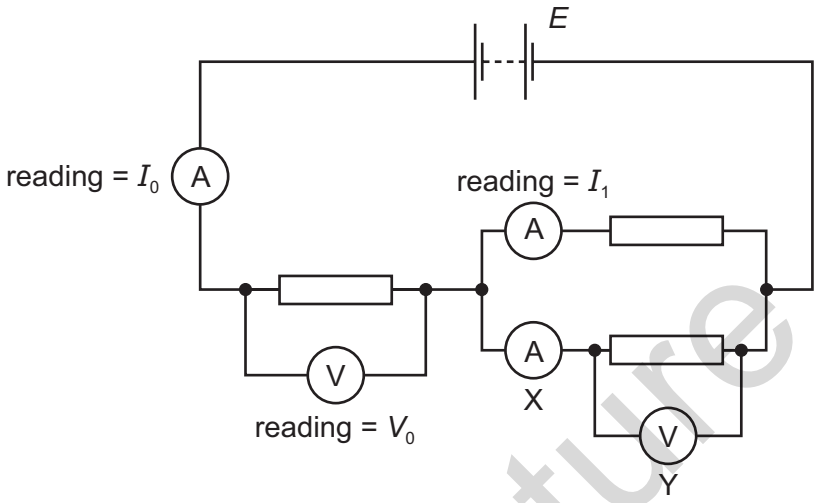

19 A battery of e.m.f. E is connected in a circuit containing three resistors.

The readings of two ammeters and a voltmeter are shown.

Which readings are shown on ammeter X and on voltmeter Y?

	X	Y
A	$I_0 - I_1$	$E - V_0$
B	$I_0 - I_1$	$E + V_0$
C	$I_0 + I_1$	$E + V_0$
D	$I_0 + I_1$	$E - V_0$

Mega Lecture

youtube.com/MegaLecture
+92 336 7801123

For Live Classes, Recorded Lectures, Notes & Past Papers visit:
https://megalecture.com/

20

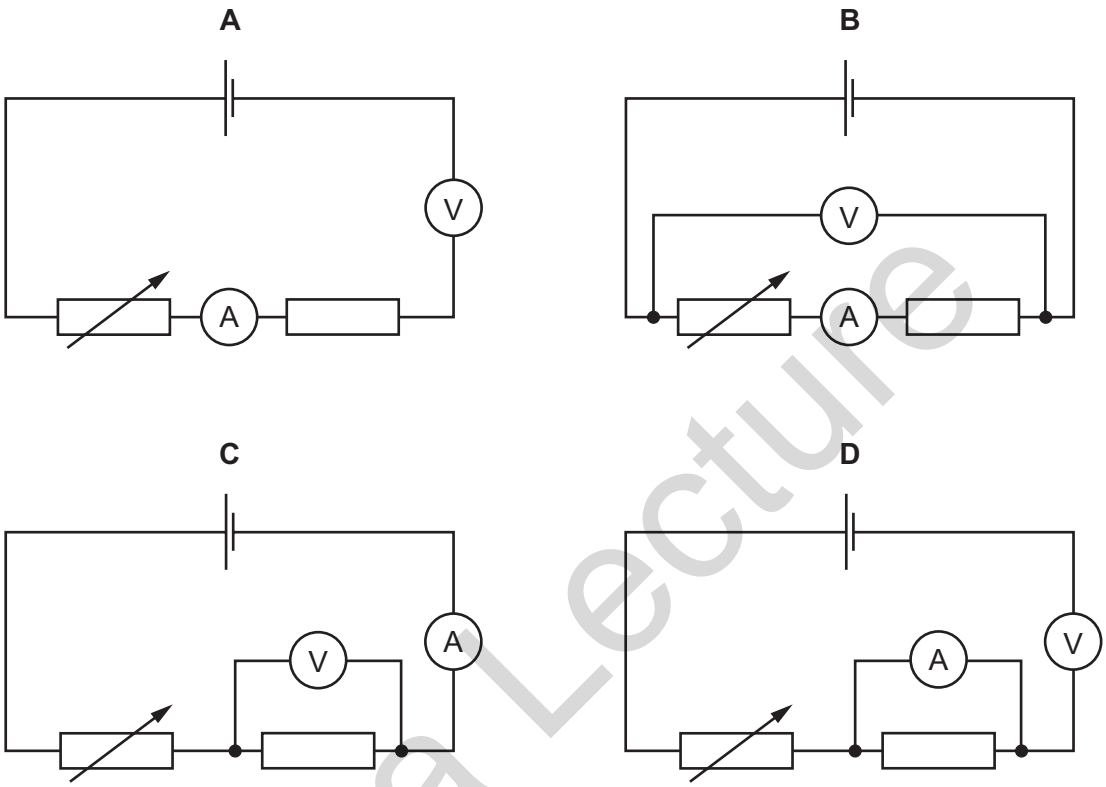

Which circuit is connected correctly to measure the current in a fixed resistor and the potential difference (p.d.) across the same resistor?

21

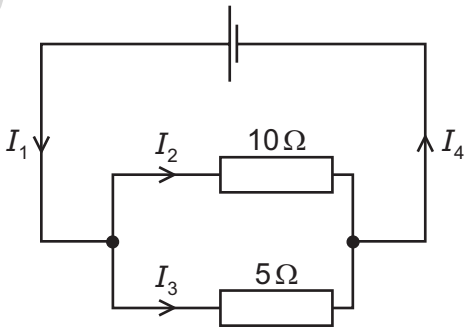

The currents in different parts of the circuit are I_1, I_2, I_3 and I_4.

Which statement is correct?

A $I_1 = I_4$ and I_2 is greater than I_3.

B $I_1 = I_4$ and I_3 is greater than I_2.

C I_2 is greater than I_1 and less than I_3.

D I_2 is greater than I_1 and greater than I_3.

Mega Lecture

youtube.com/MegaLecture
+92 336 7801123

For Live Classes, Recorded Lectures, Notes & Past Papers visit:
https://megalecture.com/

2

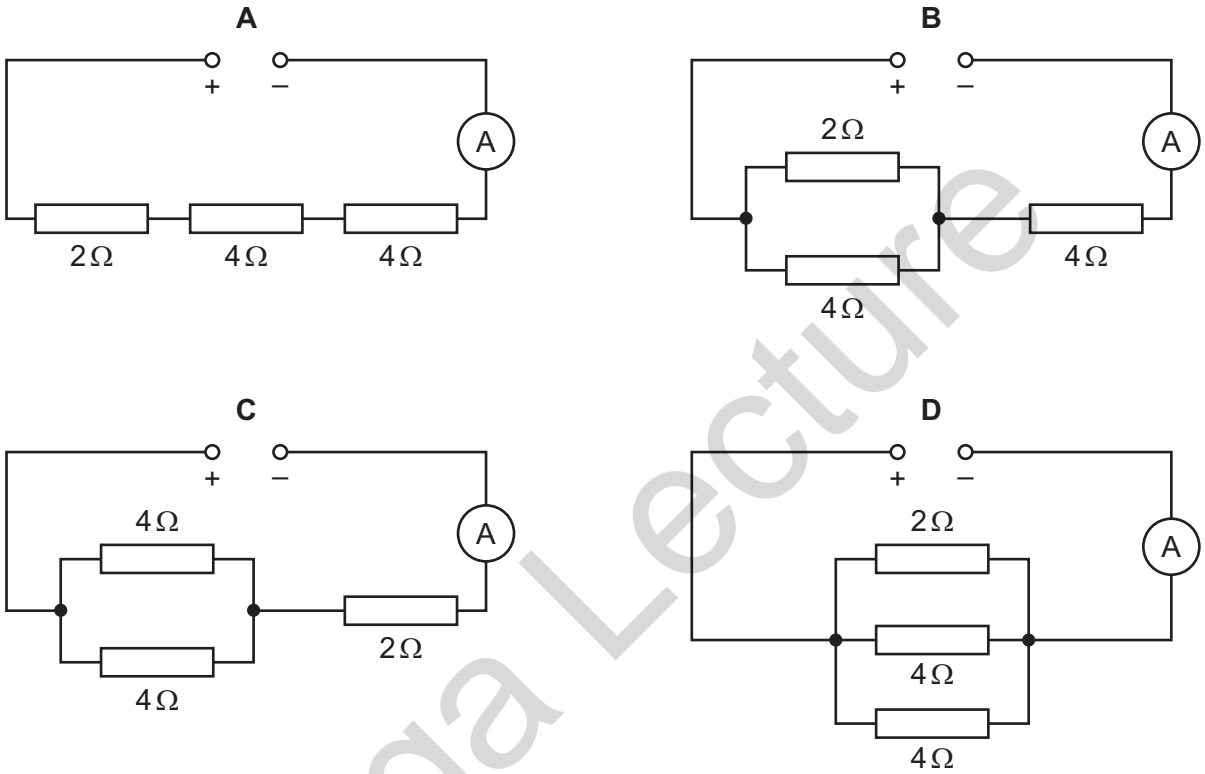

2 An ammeter is connected to three resistors and a power supply.

Which arrangement of resistors gives the greatest ammeter reading?

Mega Lecture

youtube.com/MegaLecture
+92 336 7801123

For Live Classes, Recorded Lectures, Notes & Past Papers visit:
https://megalecture.com/

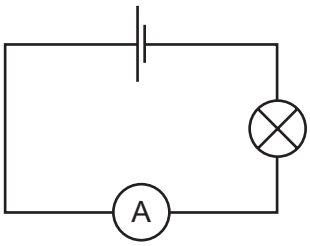

23 A cell is connected in series with an ammeter and a lamp. The reading on the ammeter is 1 A.

In which circuit, using identical lamps, ammeters and cells, is the reading on the ammeter 2 A?

A

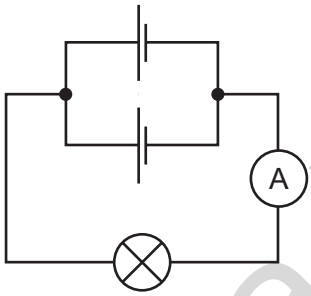

B

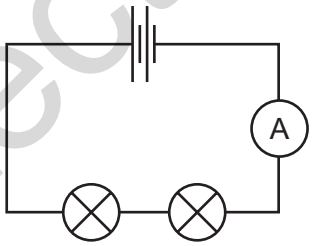

C

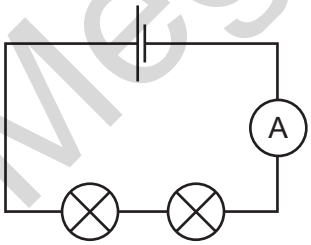

D

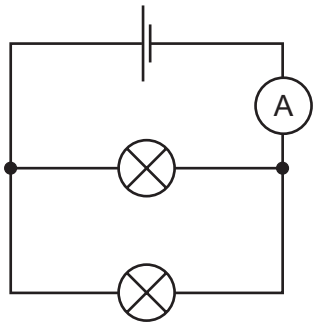

Mega Lecture

youtube.com/MegaLecture
+92 336 7801123

For Live Classes, Recorded Lectures, Notes & Past Papers visit:
https://megalecture.com/

24 In the circuits P and Q below, resistors R_1, R_2 and R_3 have different resistances.

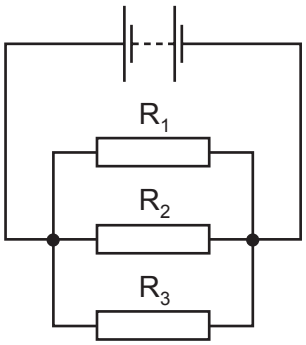

circuit P

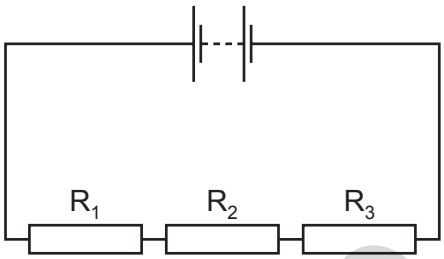

circuit Q

In which circuit are the currents in the resistors equal and in which circuit are the potential differences across the resistors equal?

	currents equal	potential differences equal
A	P	P
B	P	Q
C	Q	P
D	Q	Q

Mega Lecture

youtube.com/MegaLecture
+92 336 7801123

For Live Classes, Recorded Lectures, Notes & Past Papers visit:
https://megalecture.com/

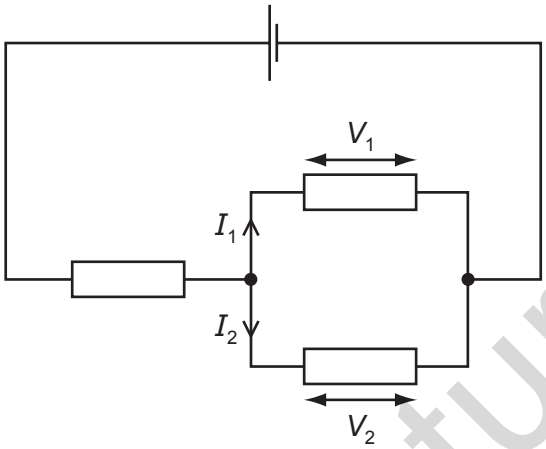

25 The circuit shows three resistors connected to a cell.

The resistors have different values of resistance.

V_1 and V_2 are potential differences and I_1 and I_2 are currents as shown.

Which pair of relationships is correct?

A $I_1 = I_2$ and $V_1 = V_2$

B $I_1 = I_2$ and $V_1 \neq V_2$

C $I_1 \neq I_2$ and $V_1 = V_2$

D $I_1 \neq I_2$ and $V_1 \neq V_2$

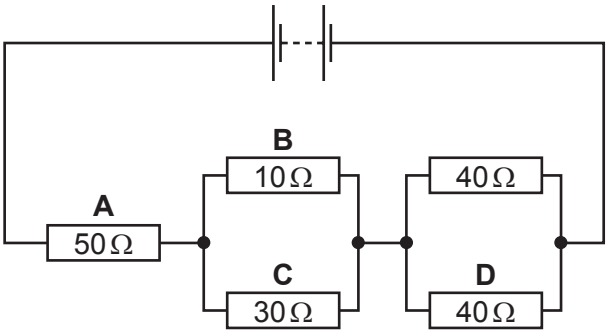

26 The diagram shows a circuit containing five resistors connected to a battery.

In which resistor is the current the smallest?

Mega Lecture

youtube.com/MegaLecture
+92 336 7801123

For Live Classes, Recorded Lectures, Notes & Past Papers visit:
https://megalecture.com/

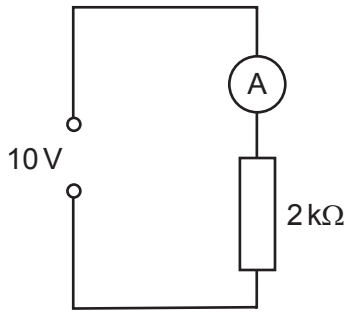

27 The diagram shows an ammeter connected in a circuit.

What is the current in the ammeter?

A 5 mA **B** 20 mA **C** 0.2 A **D** 5 A

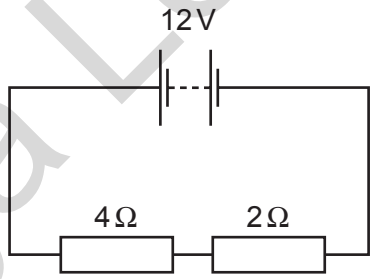

28 In the circuit shown, the potential difference (p.d.) across the 4 Ω resistor is 8 V.

What is the p.d. across the 2 Ω resistor?

A 4 V **B** 6 V **C** 8 V **D** 16 V

Mega Lecture

youtube.com/MegaLecture
+92 336 7801123

For Live Classes, Recorded Lectures, Notes & Past Papers visit:
https://megalecture.com/

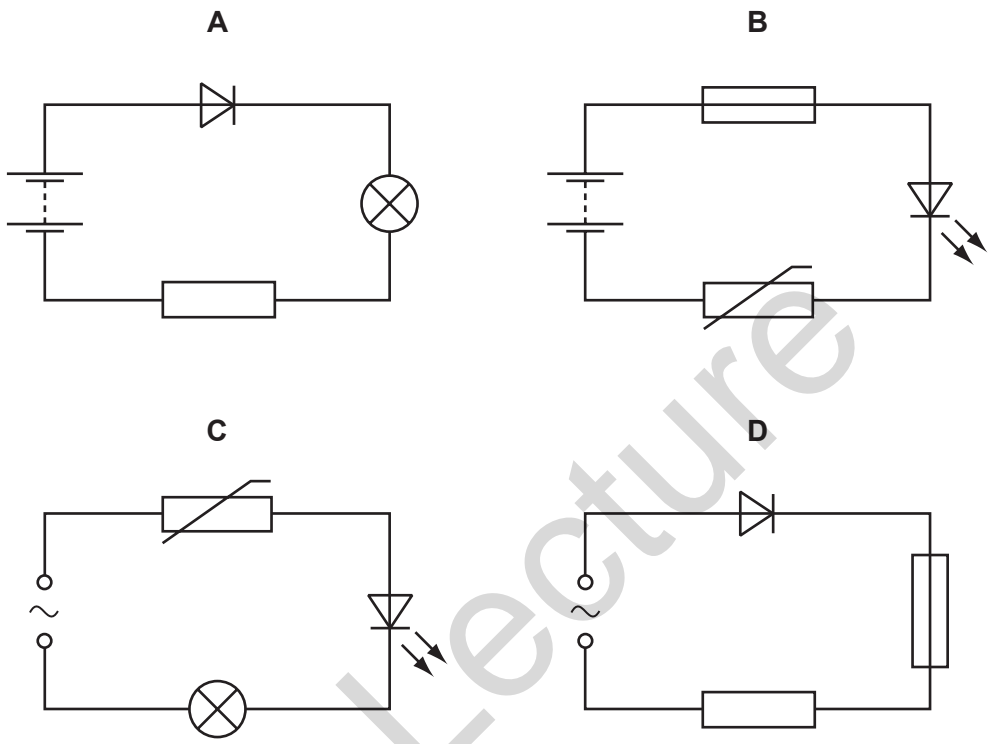

29 Which circuit contains a fuse and a rectifying diode?

30

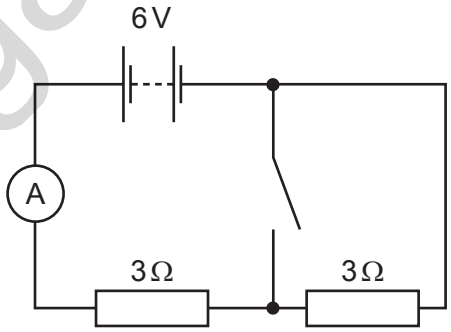

The diagram shows a circuit.

What is the reading on the ammeter when the switch is open, and the reading when it is closed?

	ammeter reading when open / A	ammeter reading when closed / A
A	1	1
B	1	2
C	2	1
D	2	2

Mega Lecture

youtube.com/MegaLecture
+92 336 7801123

For Live Classes, Recorded Lectures, Notes & Past Papers visit:
https://megalecture.com/

31

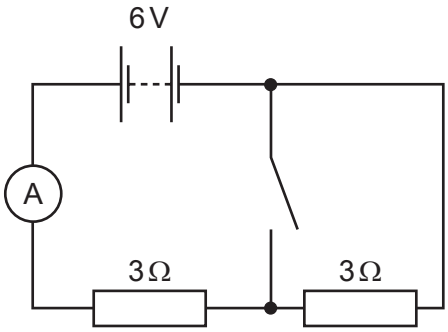

The diagram shows a circuit.

What is the reading on the ammeter when the switch is open, and the reading when it is closed?

	ammeter reading when open / A	ammeter reading when closed / A
A	1	1
B	1	2
C	2	1
D	2	2

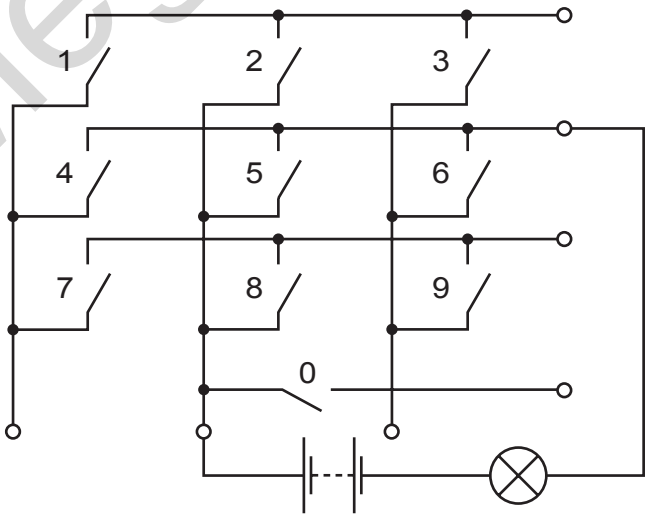

32 A student tests the circuit of a press-button telephone with a lamp and a battery.

Which single switch can be pressed to make the lamp light?

A 0 **B** 1 **C** 5 **D** 6

Mega Lecture

youtube.com/MegaLecture
+92 336 7801123

For Live Classes, Recorded Lectures, Notes & Past Papers visit:
https://megalecture.com/

33

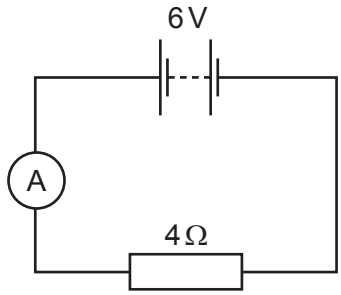

A 6 V supply is connected in series with an ammeter and a 4 Ω resistor.

What is the reading on the ammeter?

A 0.67 A **B** 1.5 A **C** 10 A **D** 24 A

34

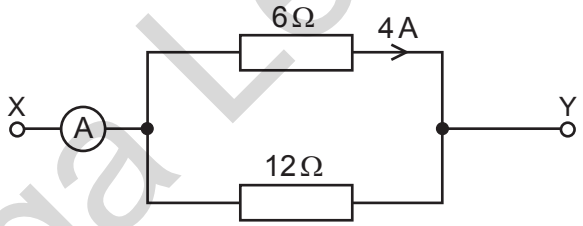

Two resistors of 6 Ω and 12 Ω are arranged in parallel. A potential difference is connected across the terminals X and Y. The current in the 6 Ω resistor is 4 A.

What is the current in the ammeter?

A 4 A **B** 6 A **C** 8 A **D** 12 A

Mega Lecture

youtube.com/MegaLecture
+92 336 7801123

For Live Classes, Recorded Lectures, Notes & Past Papers visit:
https://megalecture.com/

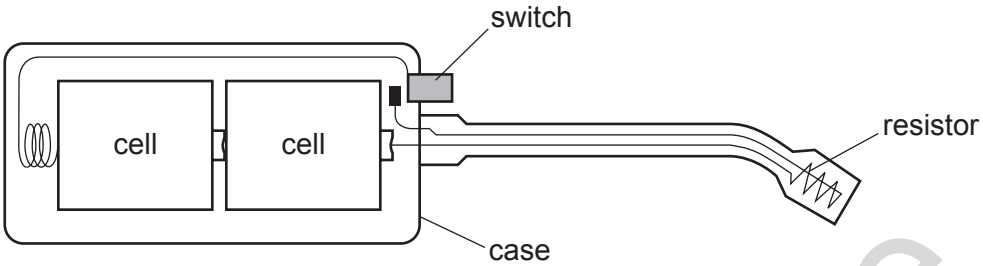

35 The diagram shows the components of a lighter for a gas cooker.

Which circuit diagram is correct for this lighter?

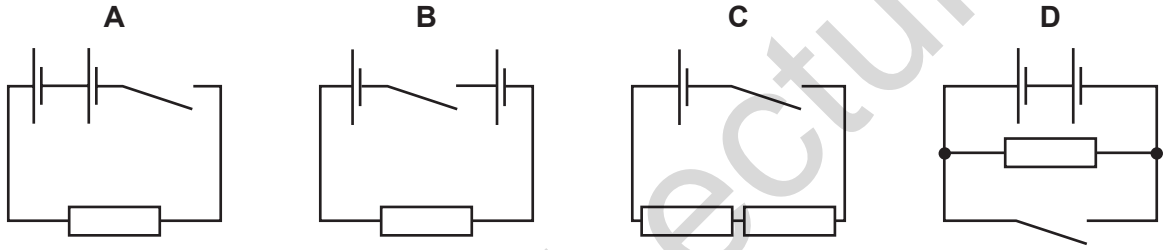

36 An electric heater is rated at 3 kW. Electrical energy costs 20 cents per kW h.

What is the cost of using the heater for five hours?

A 12 cents **B** 60 cents **C** 100 cents **D** 300 cents

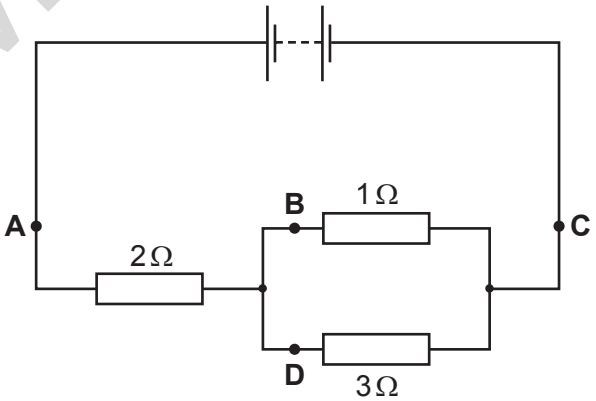

37 At which point in the circuit is the current the smallest?

Mega Lecture

youtube.com/MegaLecture
+92 336 7801123

For Live Classes, Recorded Lectures, Notes & Past Papers visit:
https://megalecture.com/

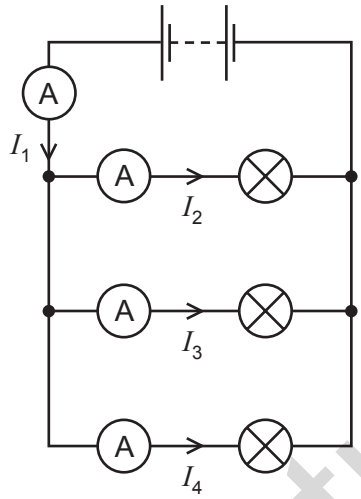

38 A student sets up the circuit shown.

The currents measured with the ammeters are shown.

Which equation is correct?

A $I_1 = I_2 + I_3 + I_4$

B $I_1 = I_2 = I_3 = I_4$

C $I_2 + I_3 = I_4 + I_1$

D $I_4 = I_3 + I_2 + I_1$

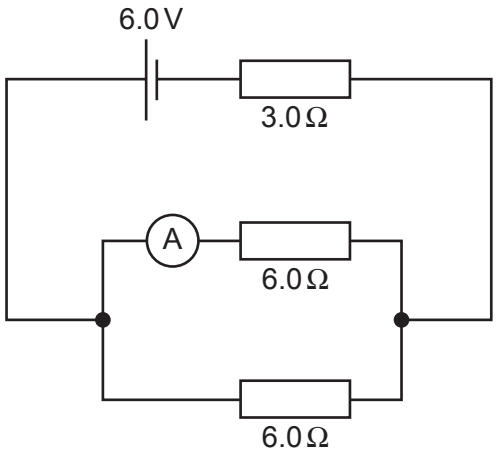

39 The following circuit is set up.

What is the reading on the ammeter?

A 0.33 A **B** 0.50 A **C** 0.67 A **D** 1.0 A

Mega Lecture

youtube.com/MegaLecture
+92 336 7801123

For Live Classes, Recorded Lectures, Notes & Past Papers visit:
https://megalecture.com/

40 Diagram 1 shows a resistor connected to a battery, an ammeter and a voltmeter.

The ammeter reading is 0.5 A and the voltmeter reading is 3.0 V.

A second identical resistor is now connected in parallel with the first resistor, as shown in diagram 2.

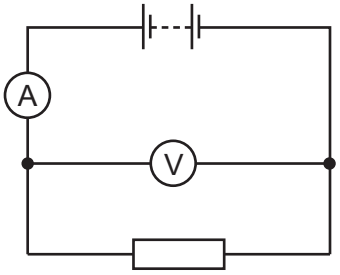

diagram 1

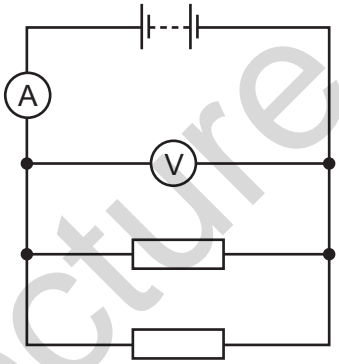

diagram 2

What are the ammeter and voltmeter readings in the circuit shown in diagram 2?

	ammeter reading / A	voltmeter reading / V
A	1.0	3.0
B	1.0	1.5
C	0.5	6.0
D	0.5	3.0

MegaLecture

youtube.com/MegaLecture
+92 336 7801123

For Live Classes, Recorded Lectures, Notes & Past Papers visit:
https://megalecture.com/

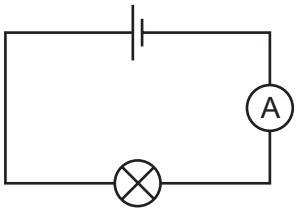

41 A cell is connected in series with an ammeter and a lamp. The current is 1 A.

In which circuit, using identical cells, lamps and ammeters, is the current reading 2 A?

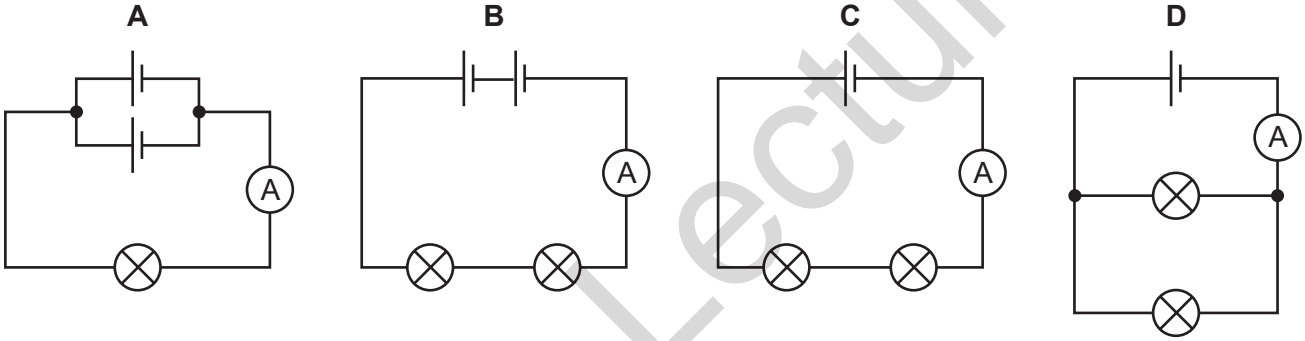

42 Which circuit contains a cell, a light-emitting diode and a fixed resistor?

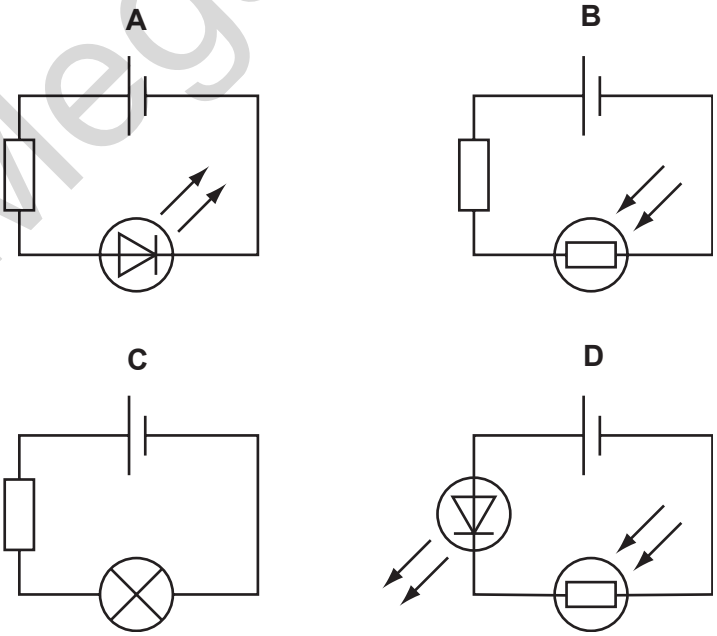

Mega Lecture

youtube.com/MegaLecture
+92 336 7801123

For Live Classes, Recorded Lectures, Notes & Past Papers visit:
https://megalecture.com/

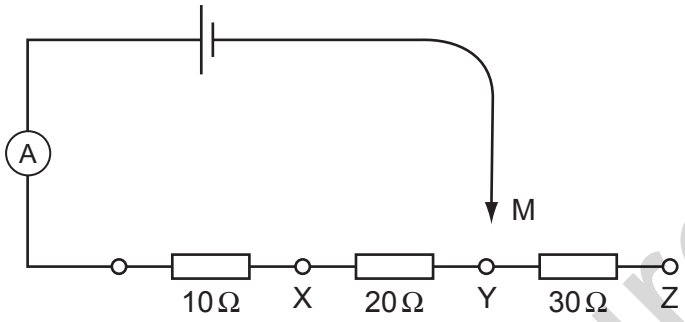

43 The diagram shows a cell connected in series with an ammeter and three resistors (10 Ω, 20 Ω, 30 Ω). The circuit can be completed by a moveable contact M.

When M is connected to X, the ammeter reads 0.6 A.

What is the ammeter reading when M is connected to Y?

A 0.1 A **B** 0.2 A **C** 0.3 A **D** 0.6 A

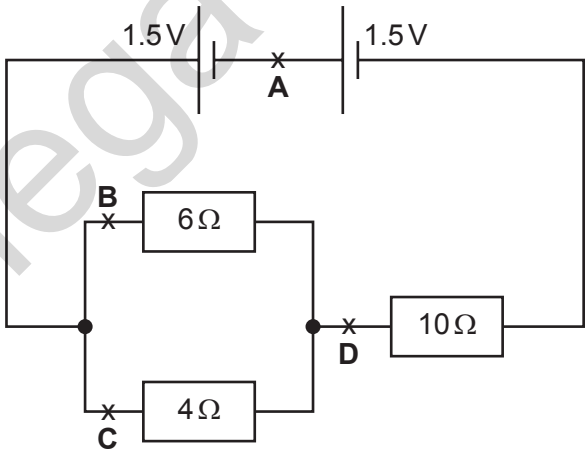

44 In the circuit shown, at which point is the current the smallest?

Mega Lecture

youtube.com/MegaLecture
+92 336 7801123

For Live Classes, Recorded Lectures, Notes & Past Papers visit:
https://megalecture.com/

45 An electrical engineer connects a diode to a radio so that:

if the battery is connected the right way round the radio works,
if the battery is connected the wrong way there is no current.

Which diagram is correct?

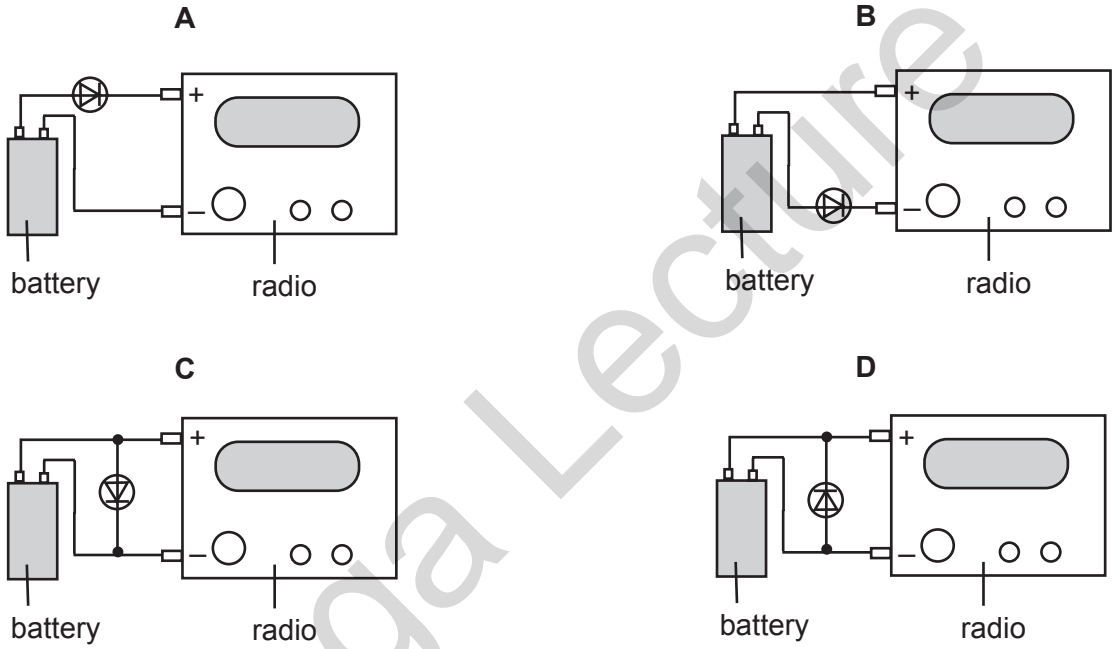

Mega Lecture

youtube.com/MegaLecture
+92 336 7801123

For Live Classes, Recorded Lectures, Notes & Past Papers visit:
https://megalecture.com/

46

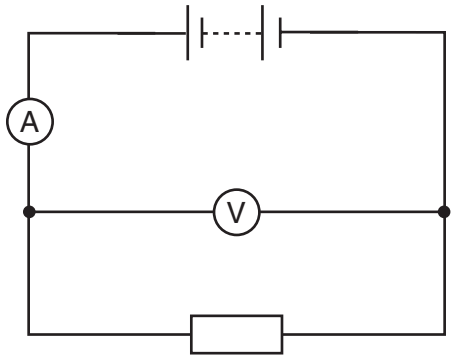

diagram 1

Diagram 1 shows a resistor connected to a battery, an ammeter and a voltmeter.

The ammeter reading is 0.5 A and the voltmeter reading is 3.0 V.

A second identical resistor is now connected in parallel with the first resistor, as shown in diagram 2.

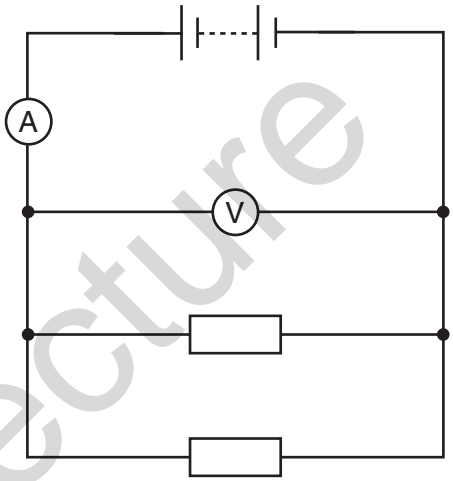

diagram 2

What are the ammeter and voltmeter readings in the circuit shown in diagram 2?

	ammeter reading / A	voltmeter reading / V
A	0.5	3.0
B	0.5	6.0
C	1.0	1.5
D	1.0	3.0

Mega Lecture

youtube.com/MegaLecture
+92 336 7801123